In the illustration below, use arrows to map out the energy transfer between organisms. The first one has been added as an example.

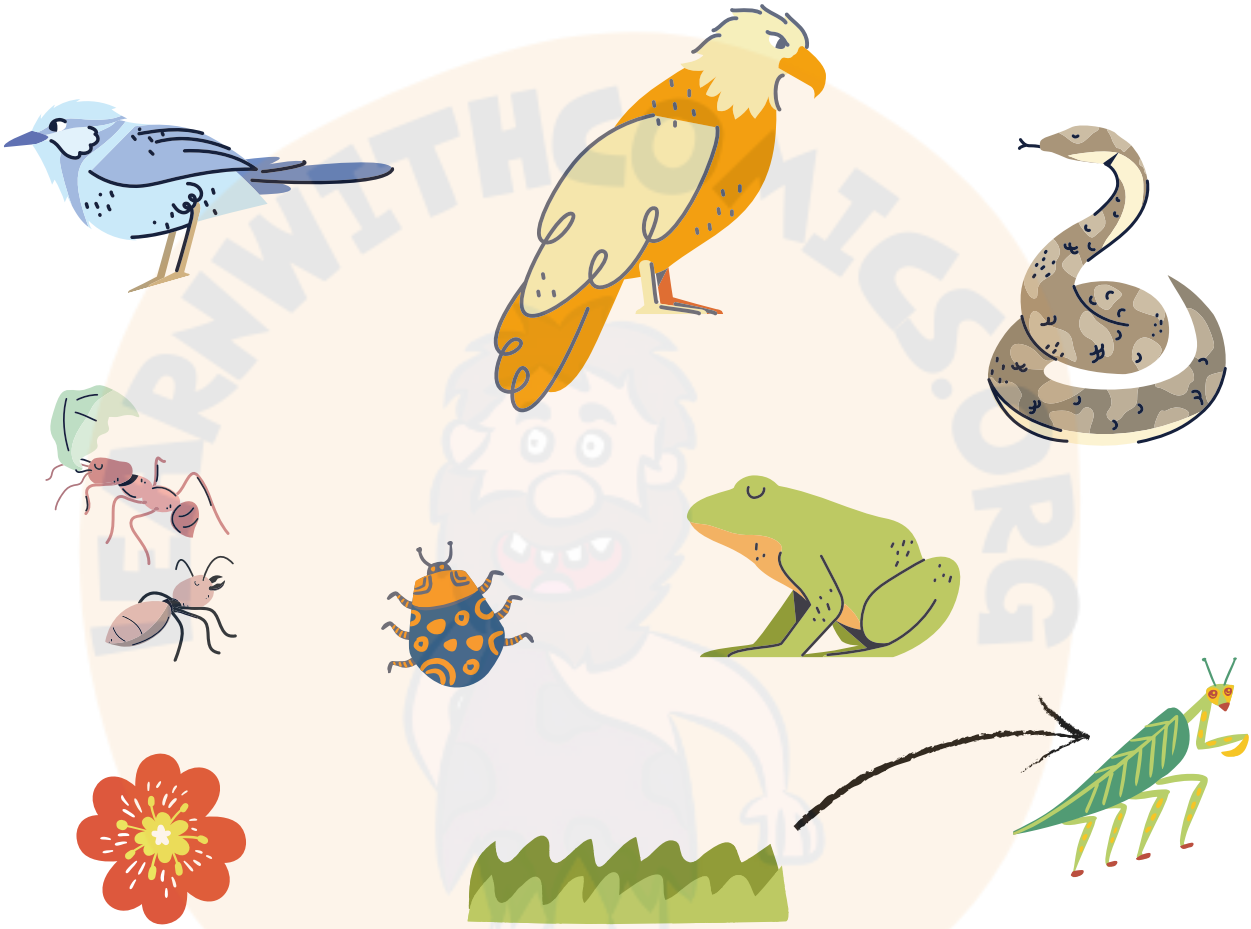

Name two producers in the food web above.

_____

_____

_____

Name three consumers in the food web above.

_____

_____

_____

What is the difference between food chains and food webs?

_____

_____

_____

Circle the man made things and tick the natural things:

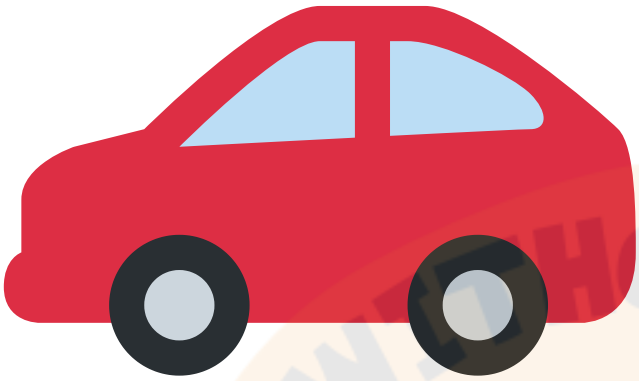

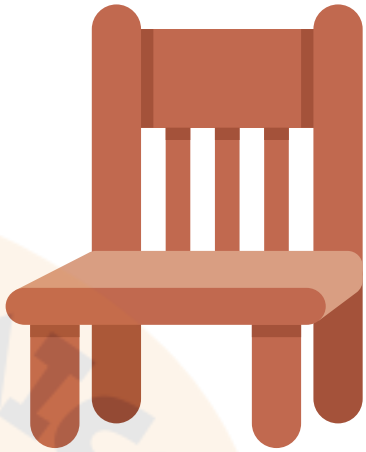

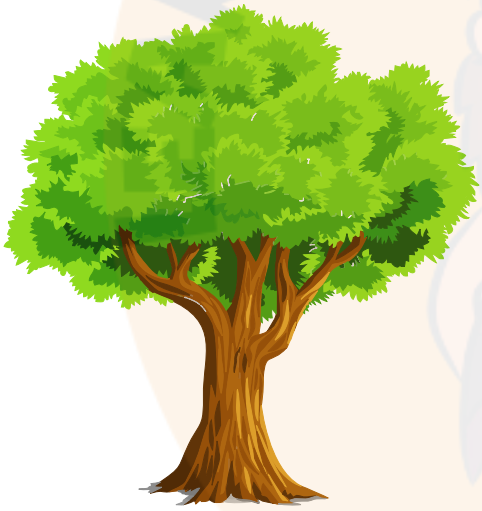

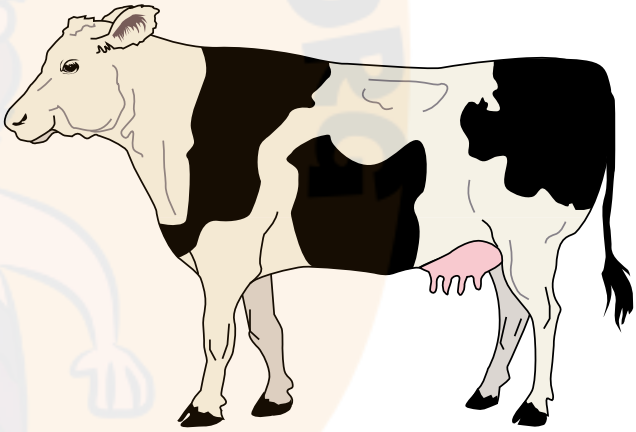

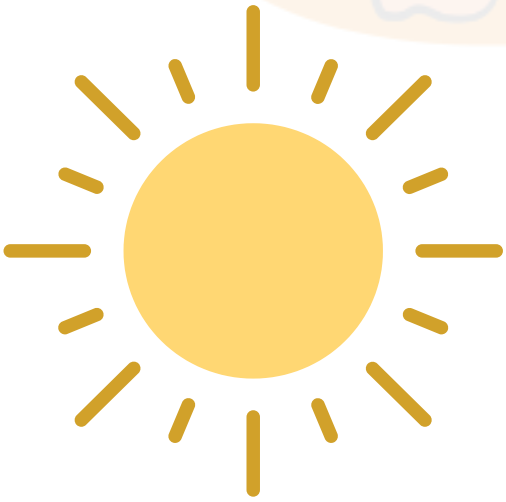

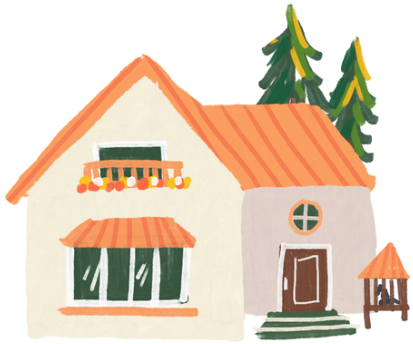

Write five points about web chain and describe about it:

1. _____

2. _____

3. _____

4. _____

5. _____

LEARNWITHCOMICS.ORG